Name

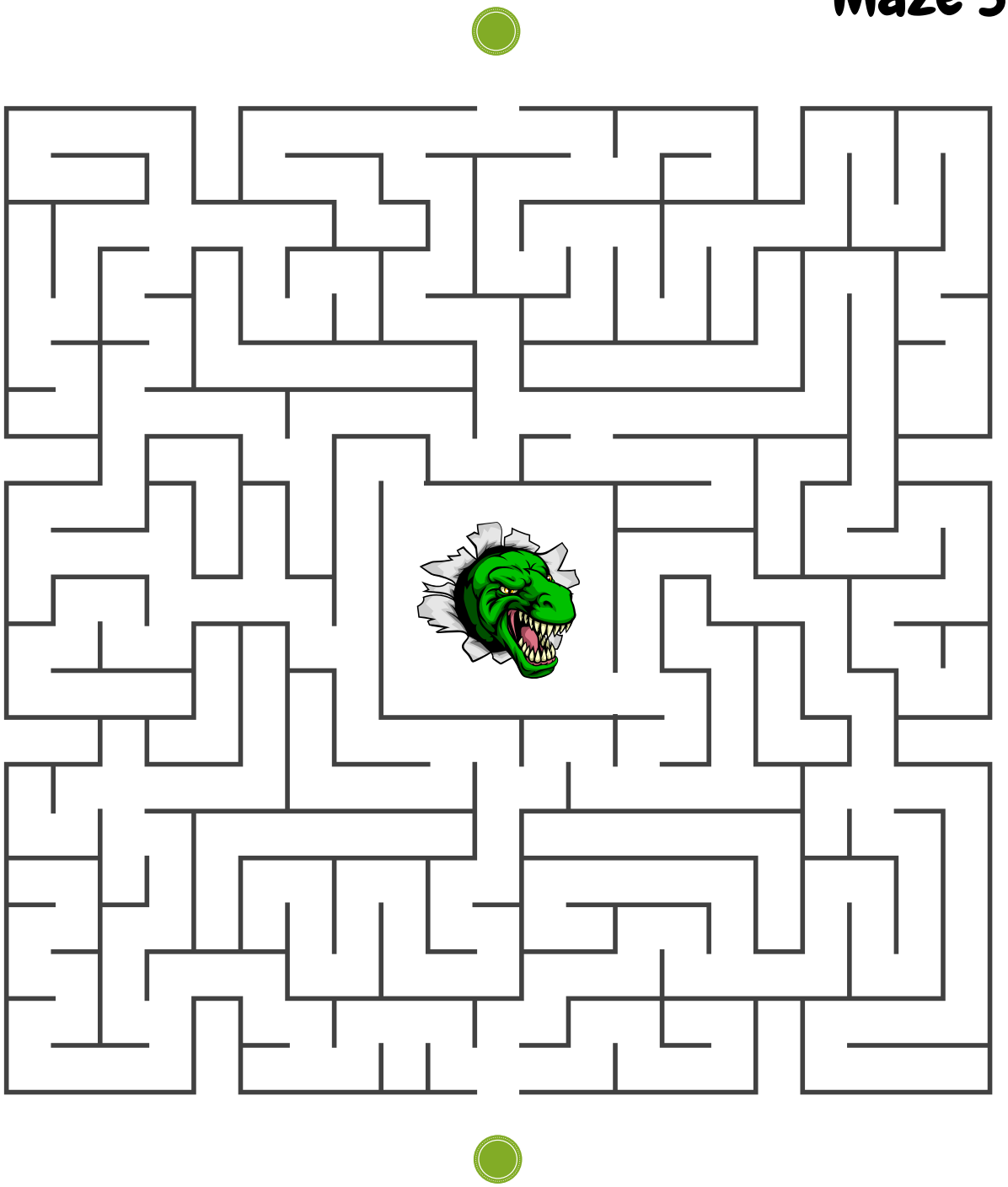

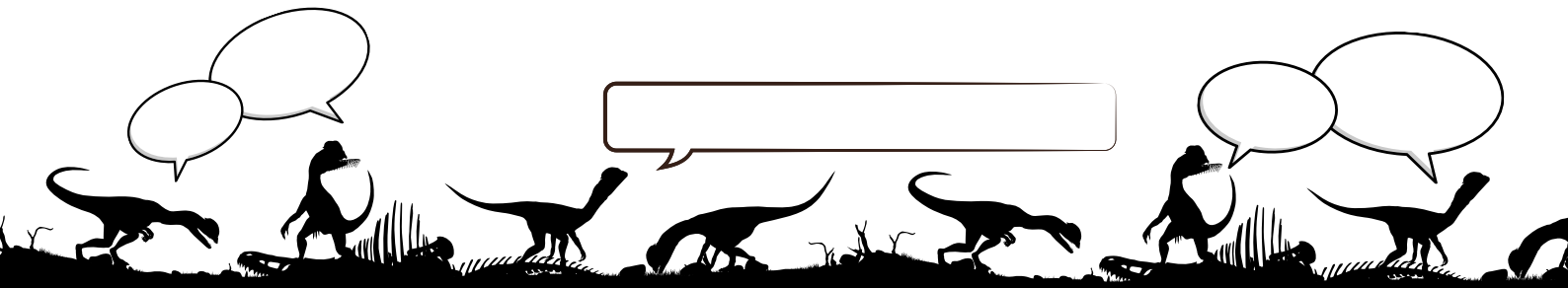

Can you find a path to the centre and join the dots?

Maze 31

Name

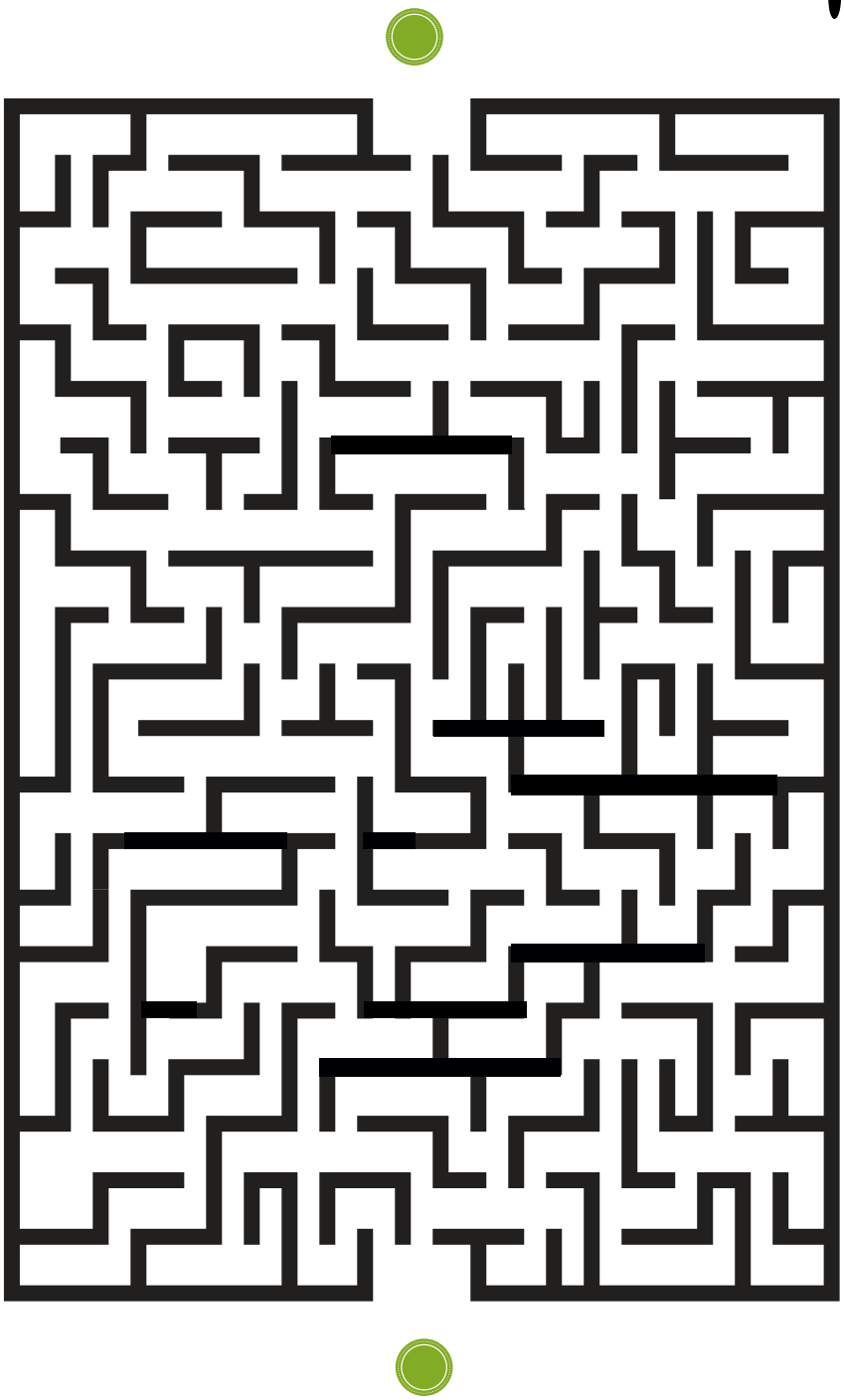

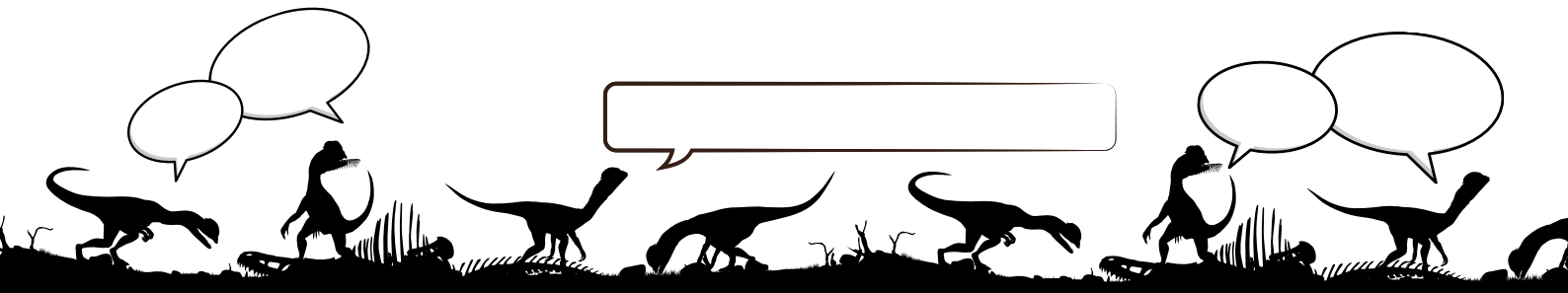

Can you find a path and join the dots?

Maze 32

Name

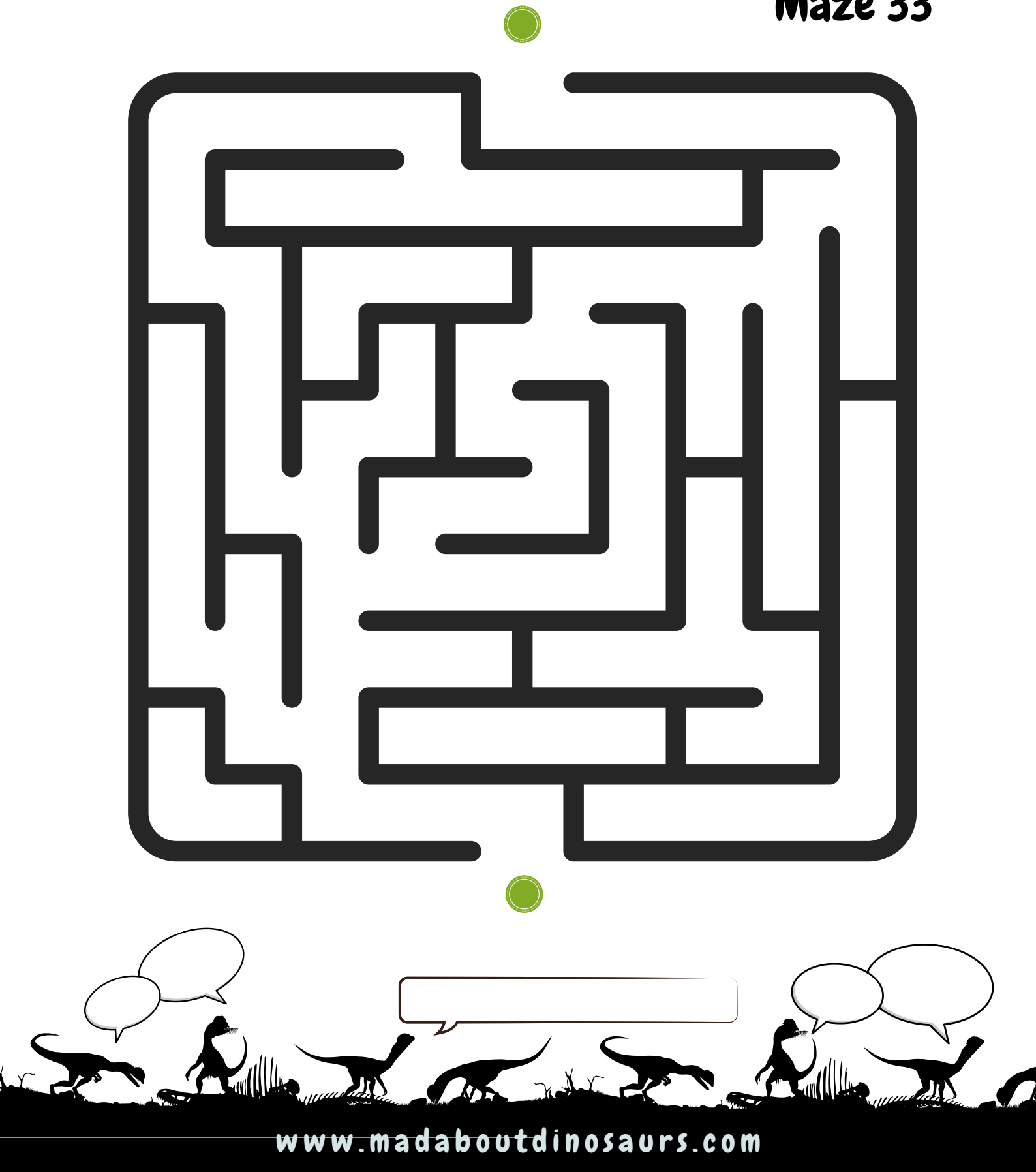

Can you find a path and join the dots?

Maze 33

Name

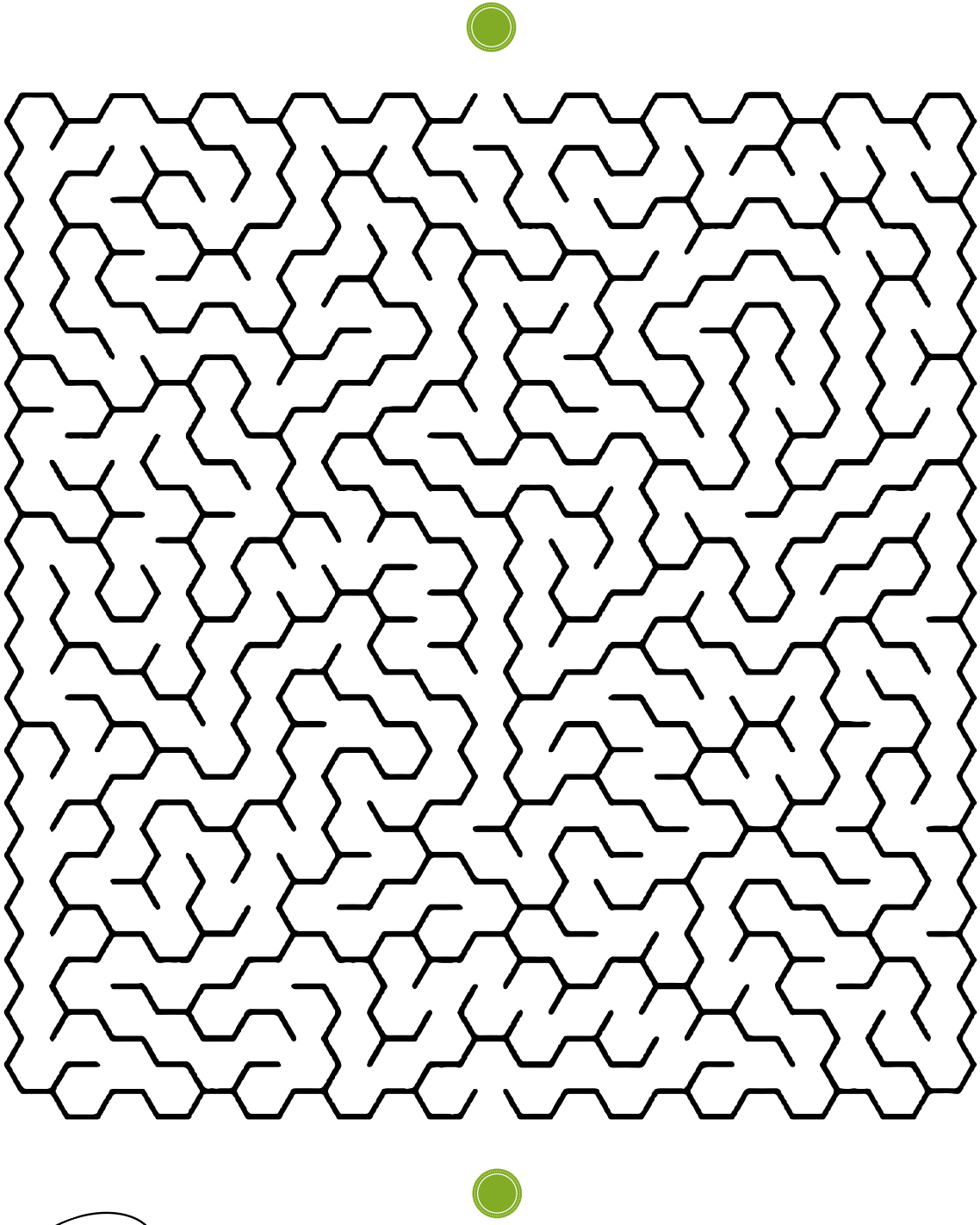

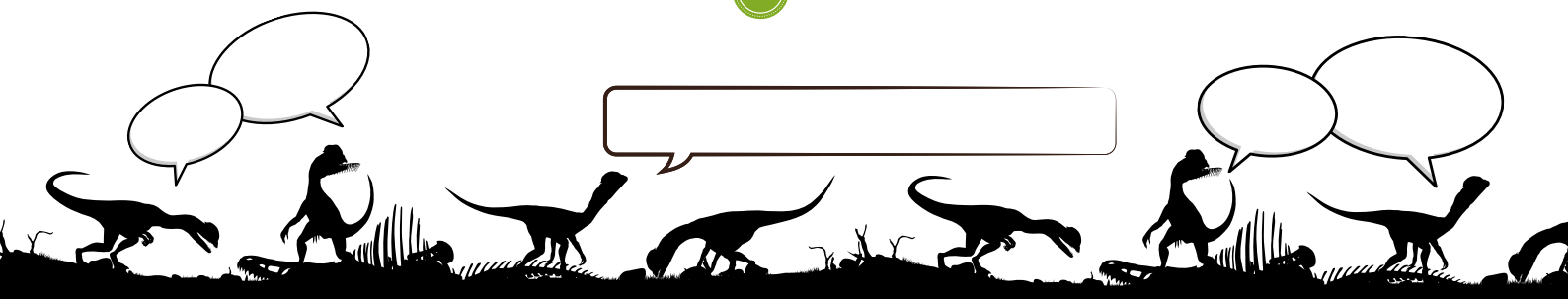

Can you find a path and join the dots?

Maze 34

Name

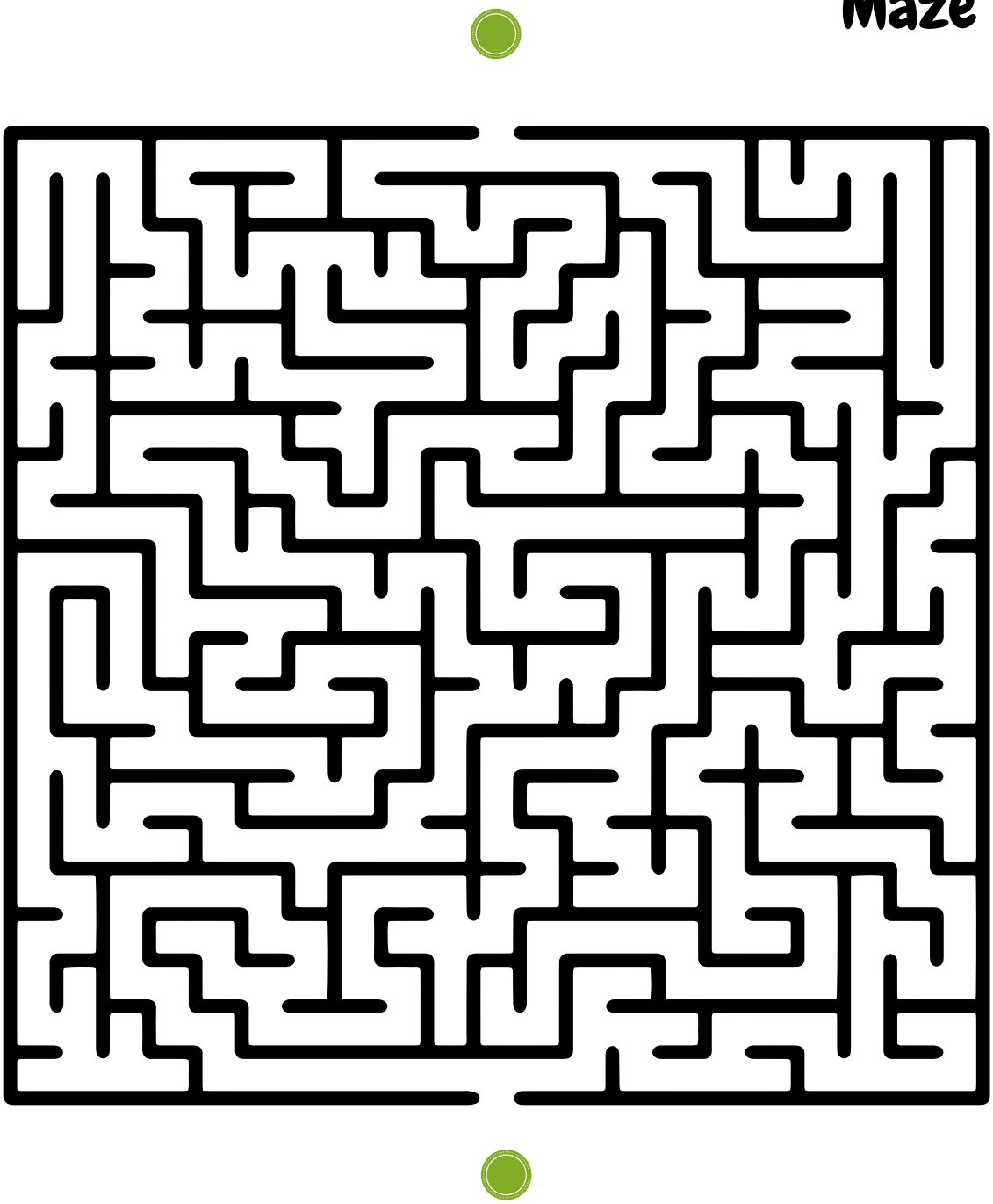

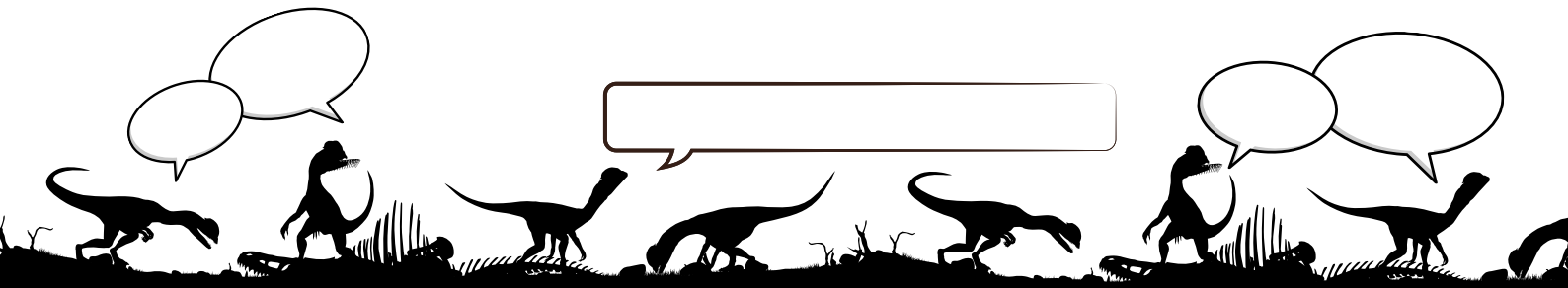

Can you find a path and join the dots?

Maze 35

Name _____

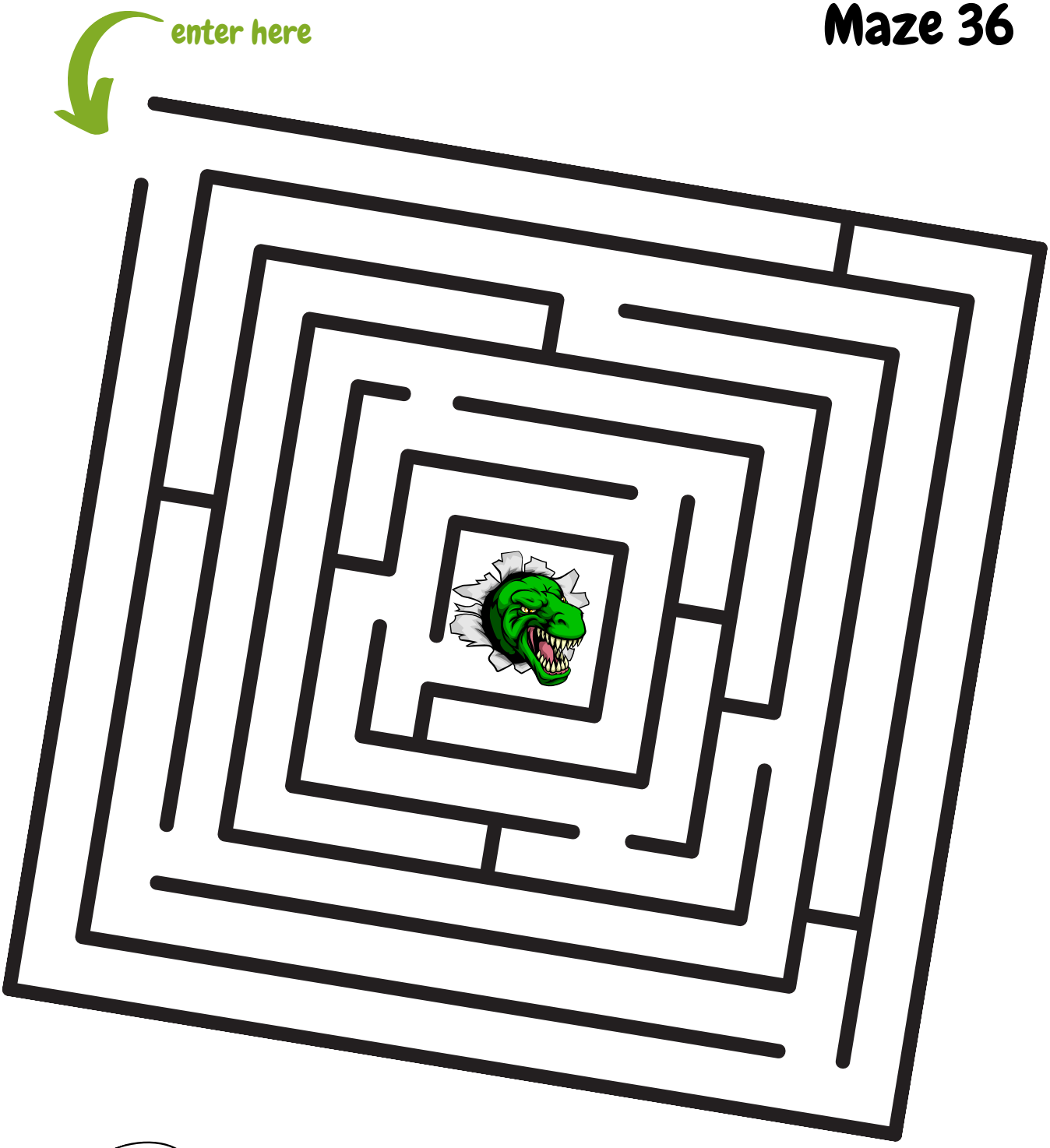

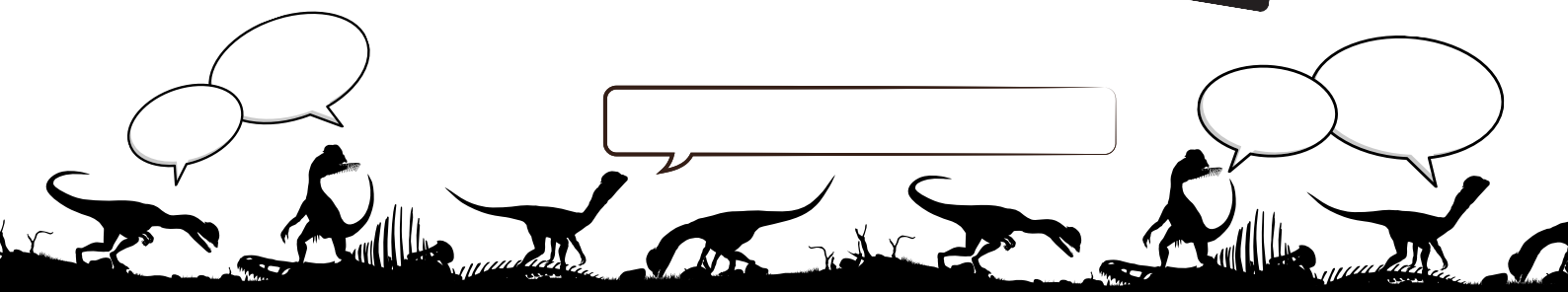

Can you find your way to the centre of the maze?

Maze 36

Name _____

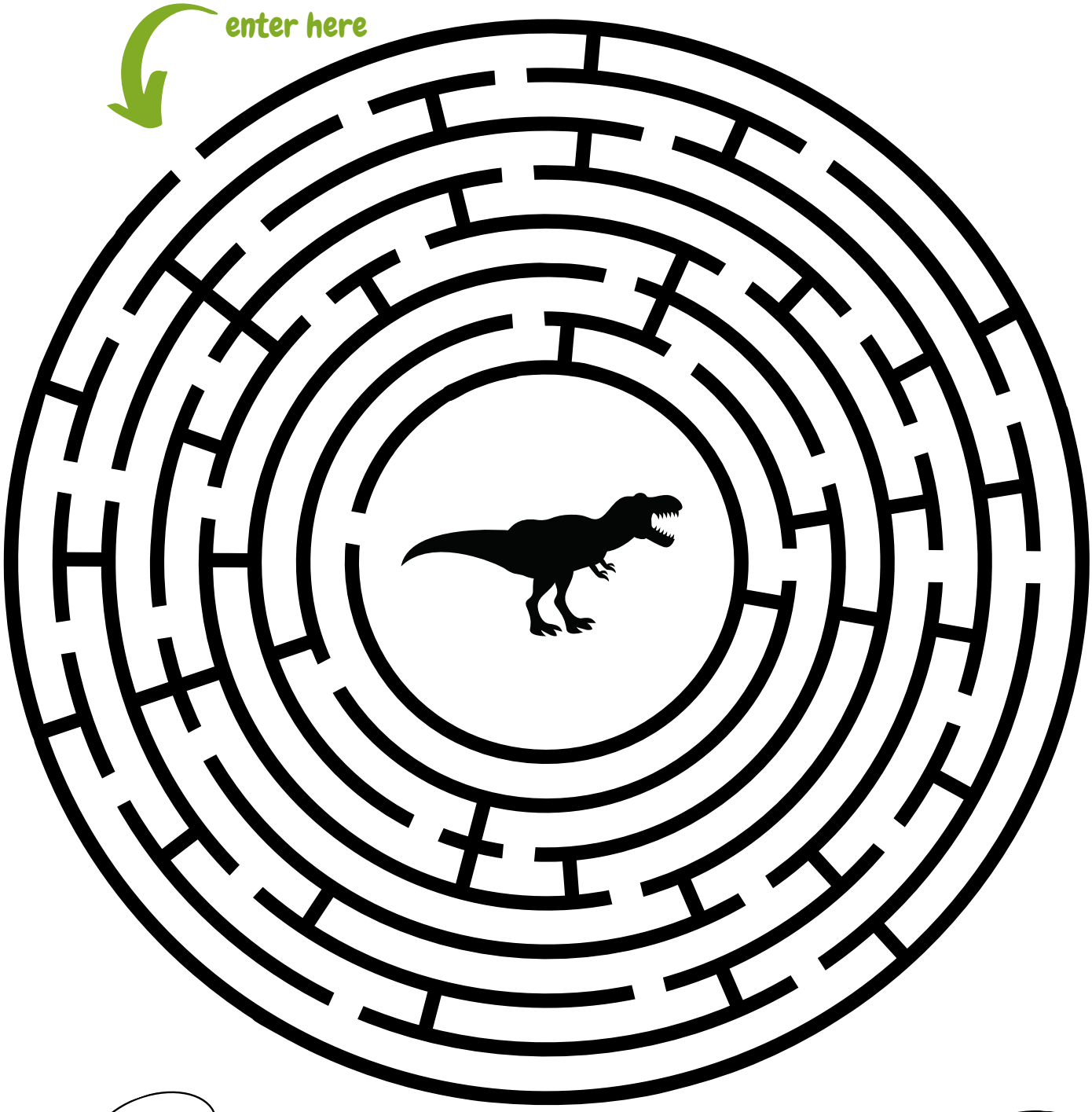

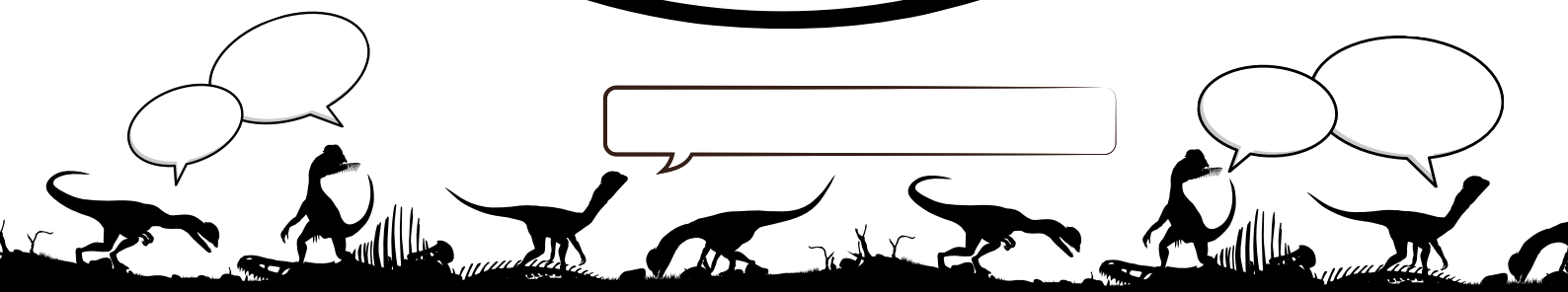

Can you find your way to the centre of the maze?

Maze 37

Name

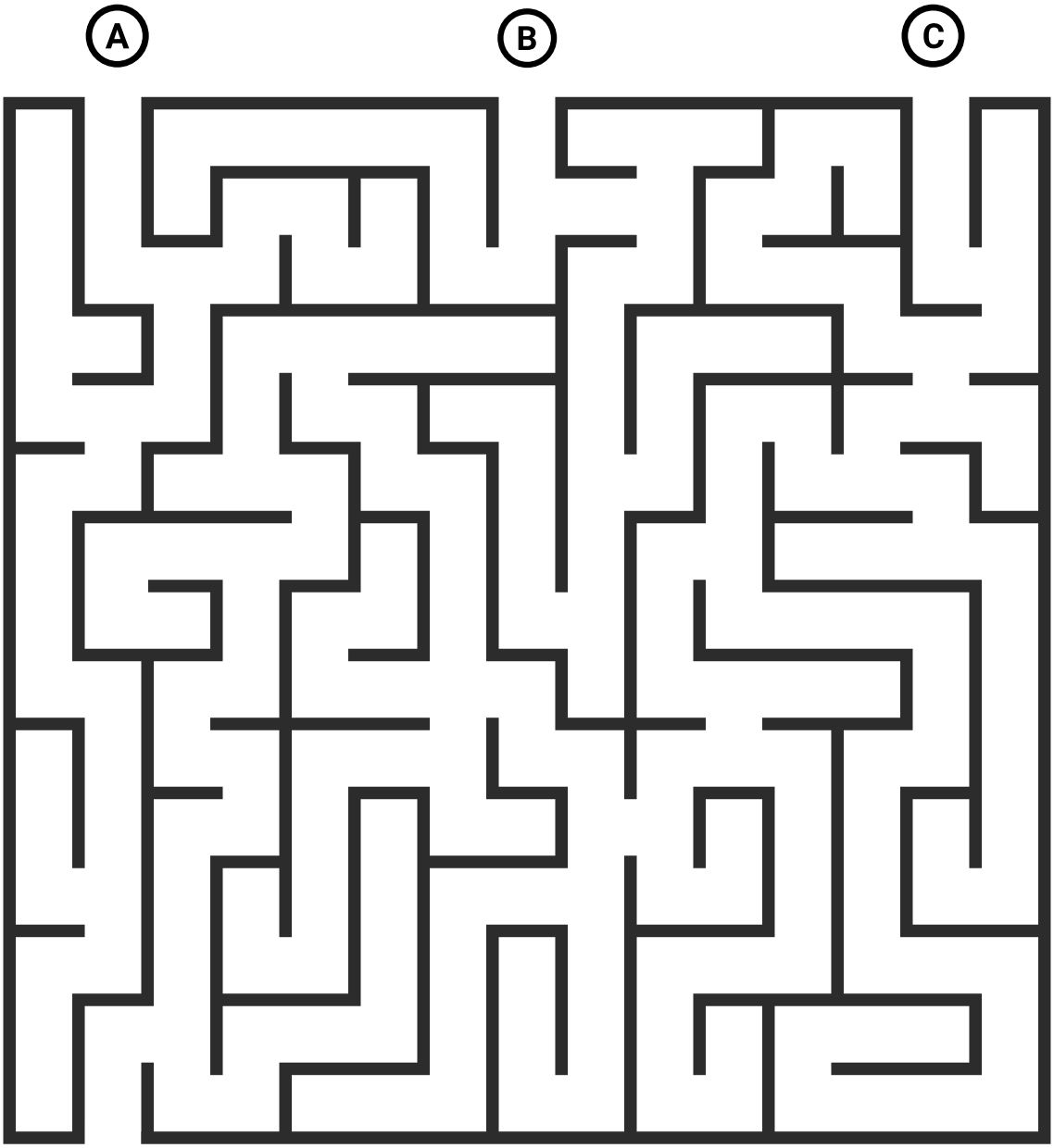

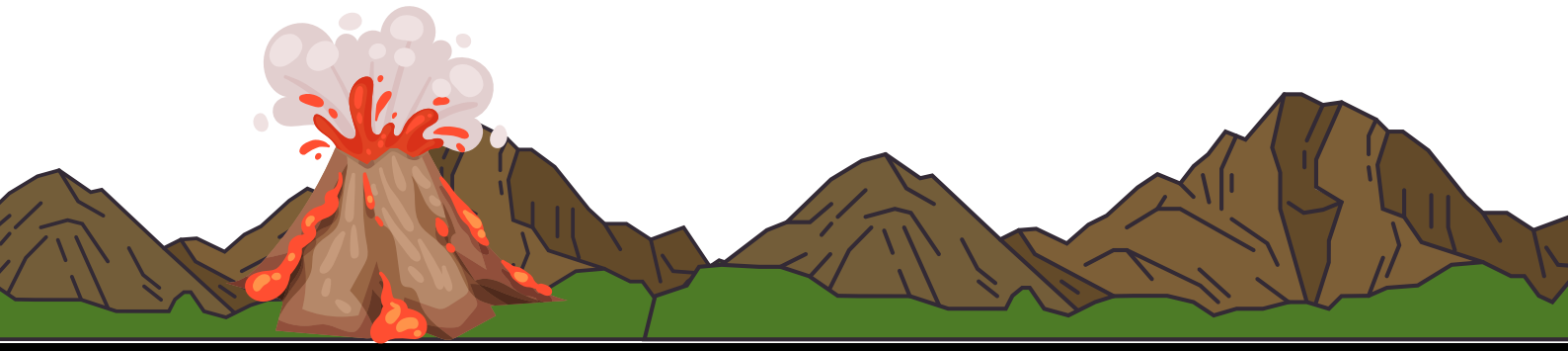

Which entrance will lead you to the volcano?

Maze 38

Name

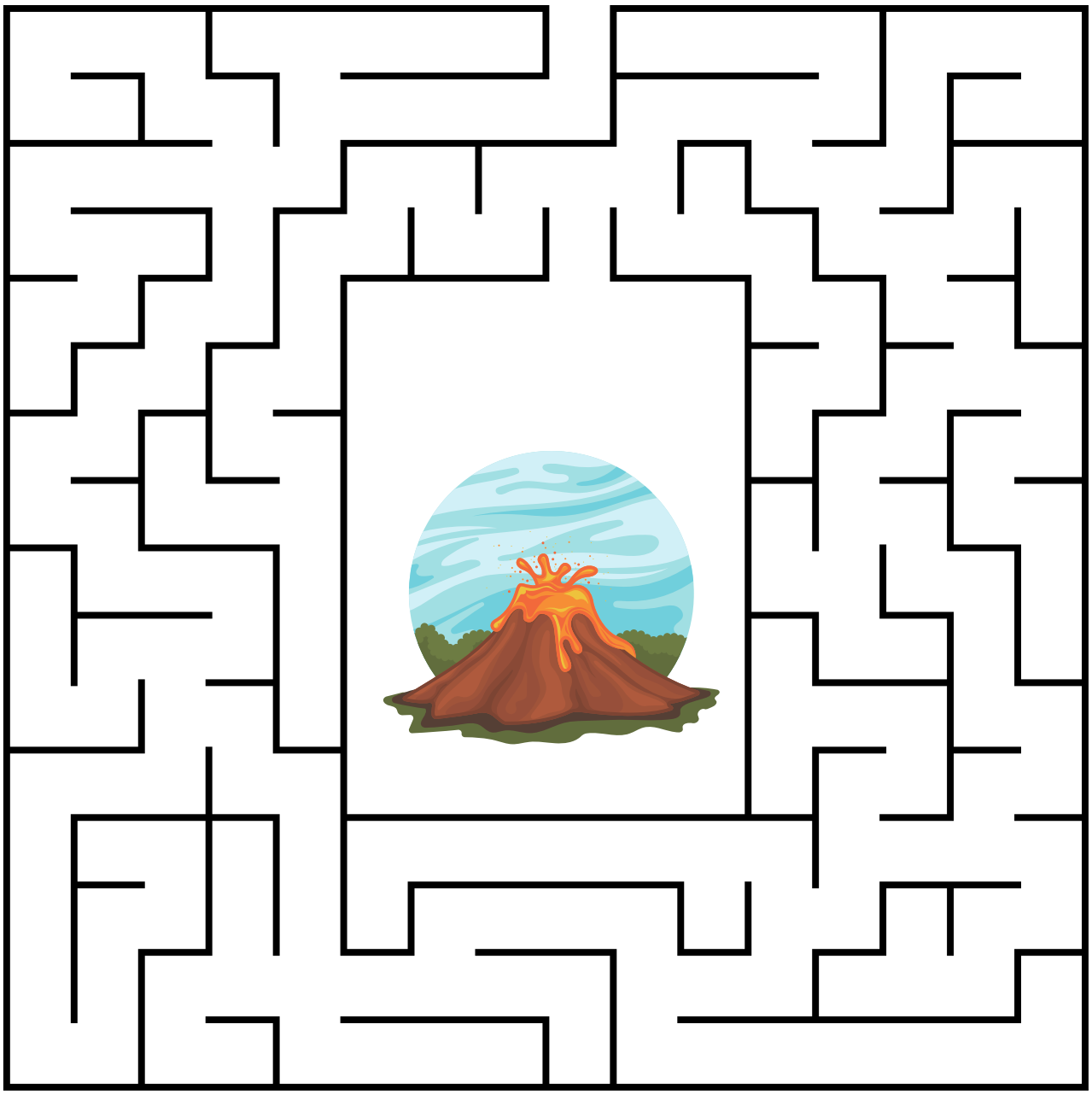

Can you find your way to the centre of the maze?

Maze 39

Name _____

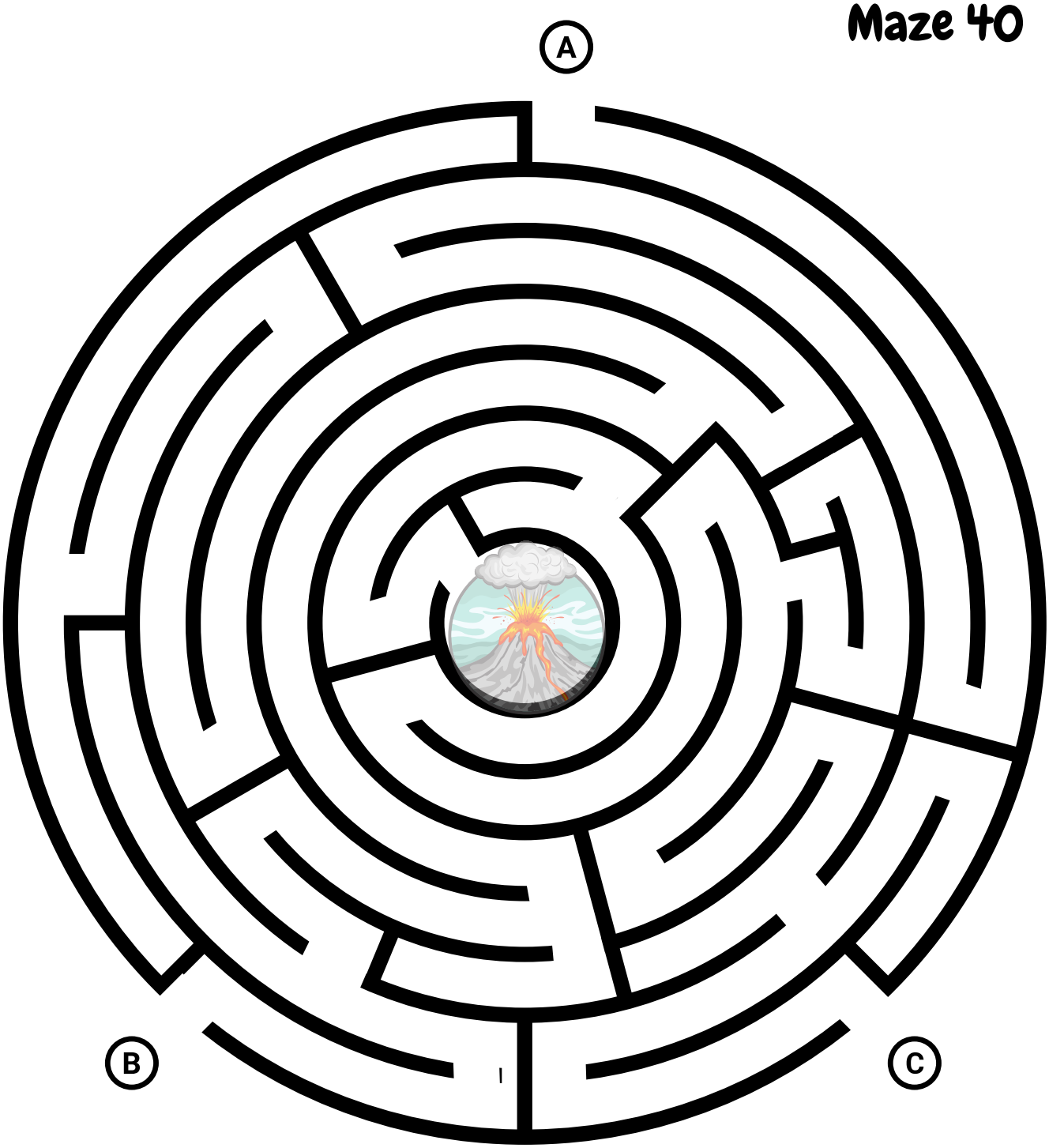

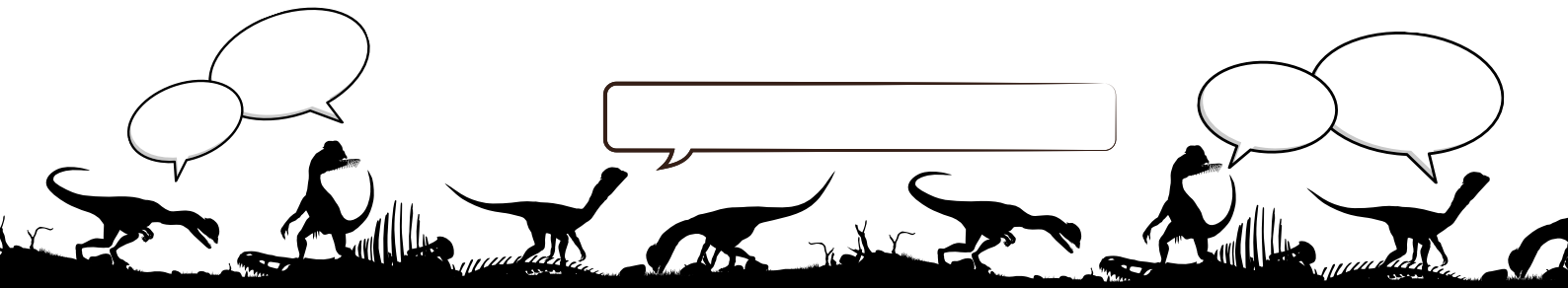

Which entrance will take you to the centre of the maze?

Maze 40